Que será

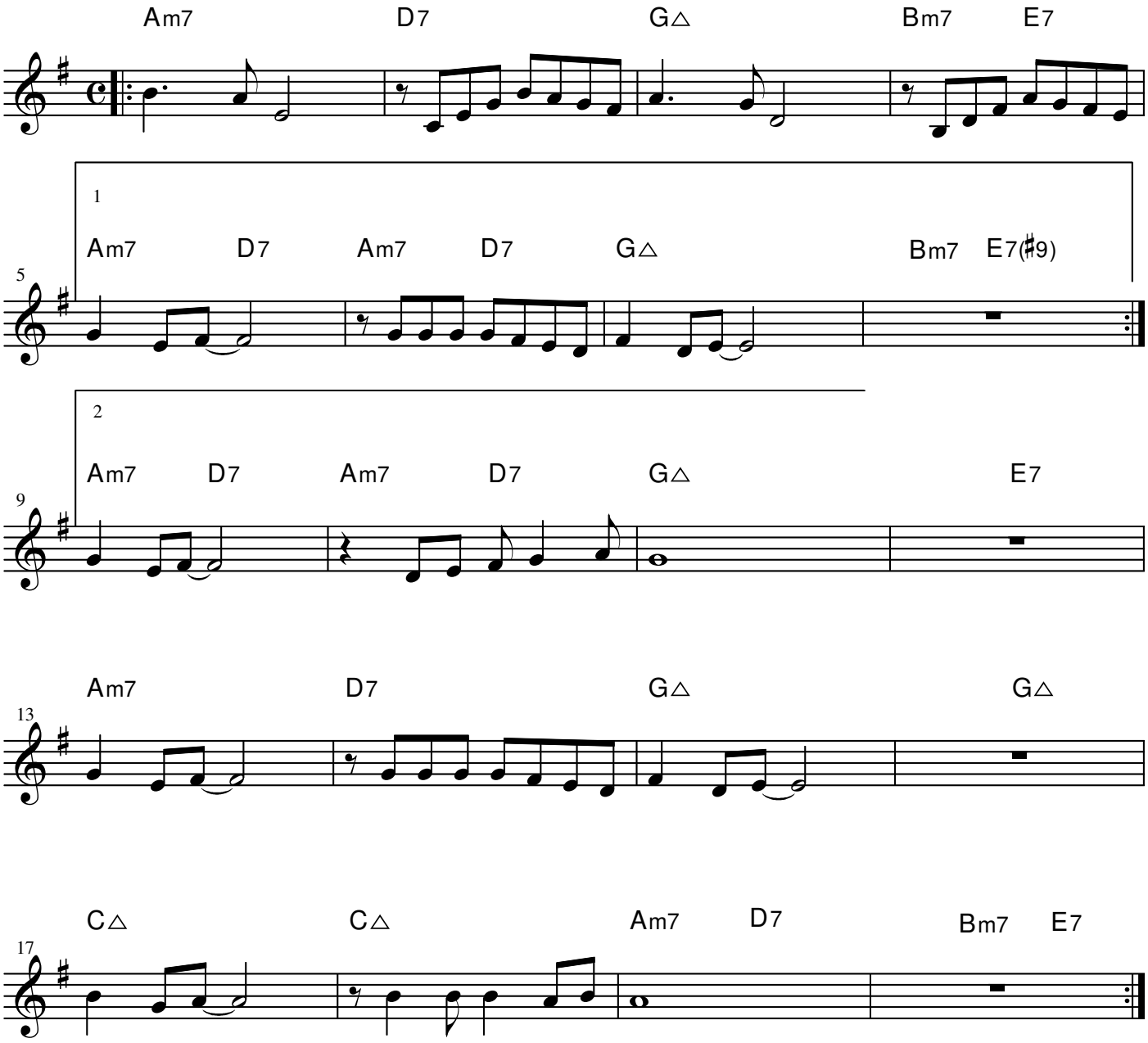
Am7 D7 G△ Bm7 E7
1
Am7 D7 Am7 D7 G△ Bm7 E7(♯9)
5
2
Am7 D7 Am7 D7 G△ E7
9
Am7 D7 G△ G△
13
C△ C△ Am7 D7 Bm7 E7
17